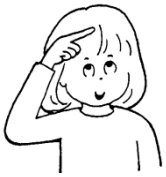

כִּתְבִי תָּרְגִּיל לְכָל צִיּוּר:

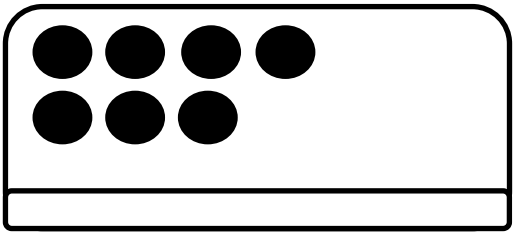

= -

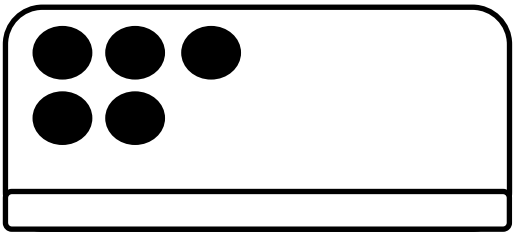

= -

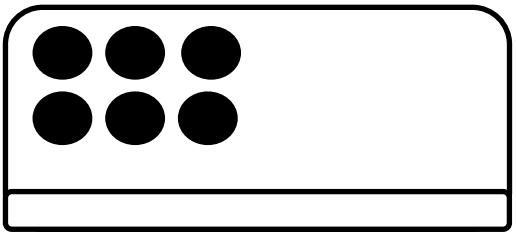

= -

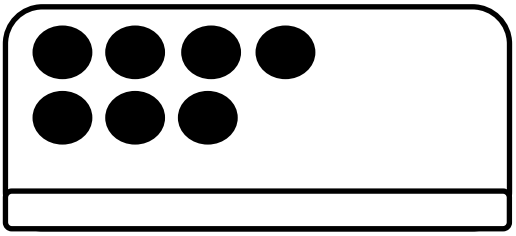

= -

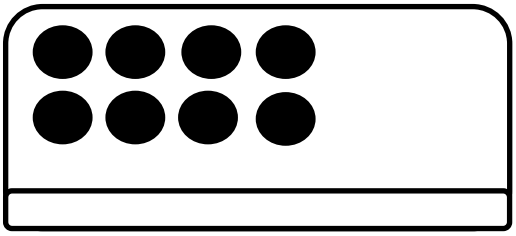

= -

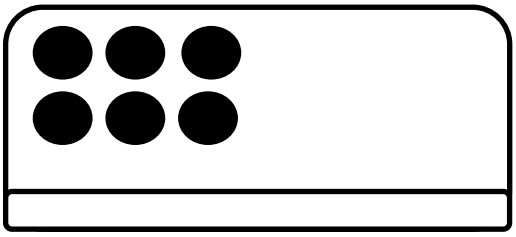

= -

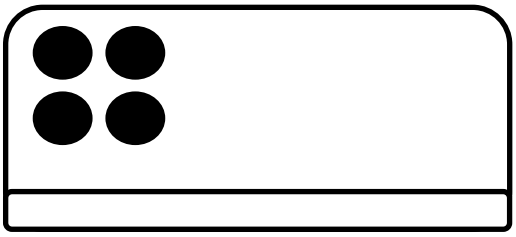

= -

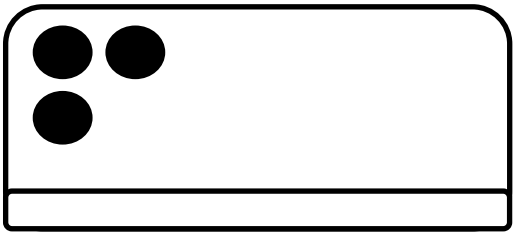

= -

ללמוד ועוד גם מסמך זה קיים במאגר "ללמוד ועוד" מביתי אחיה- **המאגר היהודי הגדול בעולם לתכני לימוד**. לקבלת קבצים נוספים פנו ל- lilmodvaod@achiya.org.il